Wednesday 2nd February 2022

Lesson Objective: To calculate how to give change.

★ Success Criteria ★		Me	Miss B
★	I can calculate change for pennies		
1	I can calculate change from a £10		
2	I can calculate change and whether it is correct		
3	I can calculate change use different methods		
GD	I can convert interchangeably between pounds and pence		

Red

1 How much change would you get from a £10 note?

a)

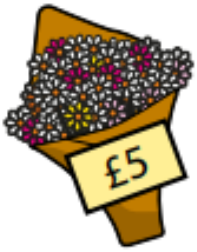

£ ☐ and ☐ p

b)

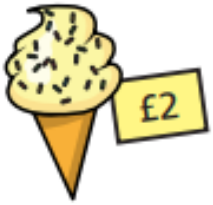

£ ☐ and ☐ p

c)

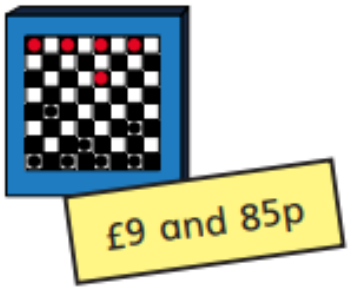

£ ☐ and ☐ p

d)

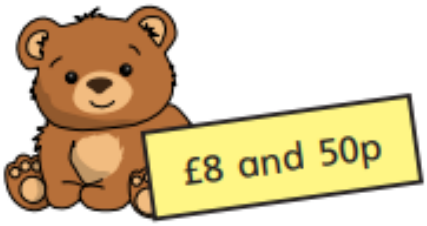

£ ☐ and ☐ p

e)

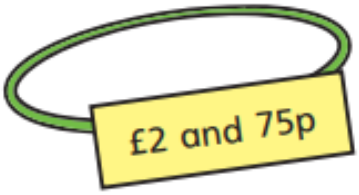

£ ☐ and ☐ p

Yellow

Annie buys some crayons.

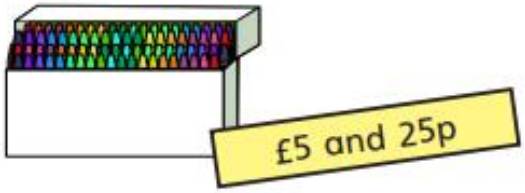

She pays with this money.

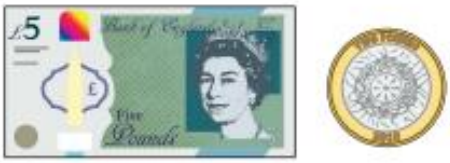

She gets this change.

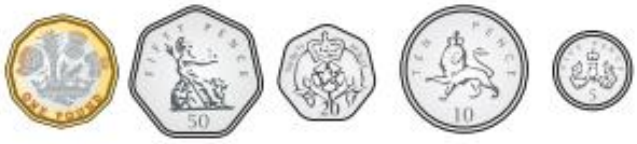

Has Annie been given the correct amount of change?

_____

Explain your answer.

_____

_____

Huan buys a hot chocolate for £2 and 60p.

He pays with a £5 note.

How much change does he get?

£ ☐ and ☐ p

Green

Dani buys a milkshake.

She pays with a £5 note.

She gets £2 and 60p change.

How much did the milkshake cost?

£ ☐ and ☐ p

Ms Hall has £9 to buy breakfast.

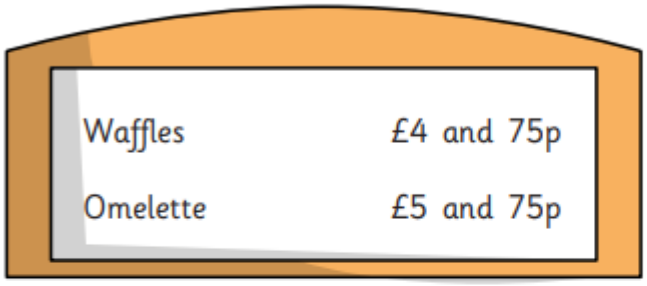

She gets £4 and 25p change.

Waffles	£4 and 75p
Omelette	£5 and 75p

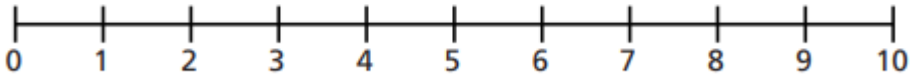

Which breakfast does Ms Hall buy?

Use a number line to explain your answer.

Ms Hall buys the _____ for breakfast.

A train ticket costs £3 and 60p.

A bus ticket costs £2 and 85p.

Mr Khan buys a train and a bus ticket.

He pays with a £10 note.

How much change does he get?

£ ☐ and ☐ p