Name: _____

Class: _____ **Date:** _____

1 What is **154 + 29**?

2 What is **700 – 537**?

3

		5	6	9	1
	+	2	6	8	9

4

		9	3	4	2											
	–	2	7	5	8											

Lay out and solve these questions.

5 **7473 – 827 =**

6 **325 × 6 =**

7 **673 × 8**

8 What is $\frac{3}{5}$ of **155**?

9 Lay out and solve: **14 × 27 =**

10

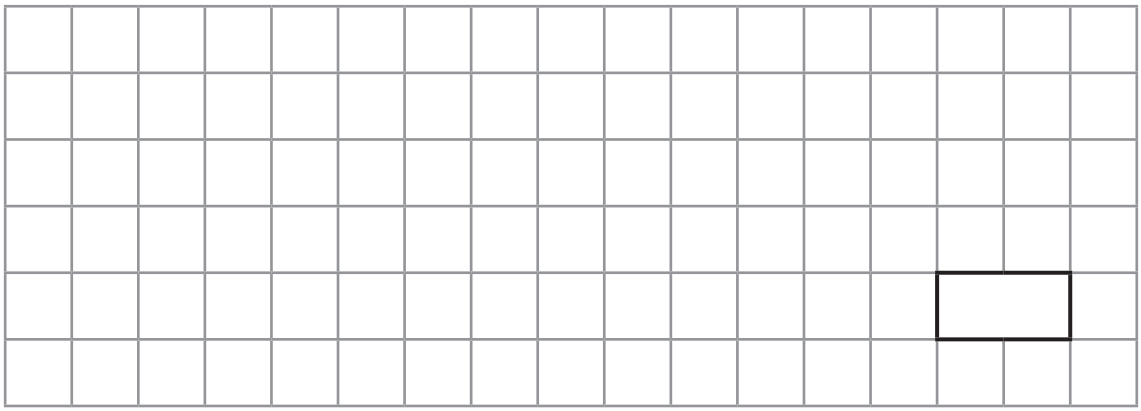

What is **156 ÷ 6**?

1

For teacher use

Your mark	_____ out of 10
What went well	
How to improve	

ISBN 978-0-435-17131-5