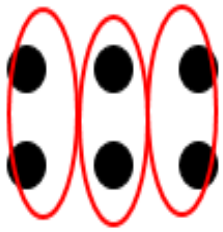		
6 ÷ 2 = 3	12 ÷ 2 =	18 ÷ 2 =
14 ÷ 2 =	16 ÷ 2 =	20 ÷ 2 =

20 ÷ 4 = 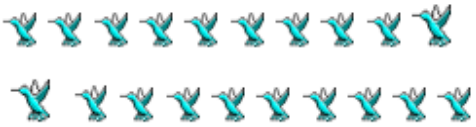	12 ÷ 3 = 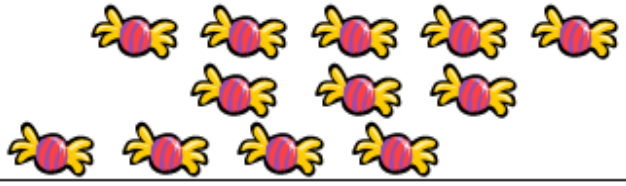
15 ÷ 3 = 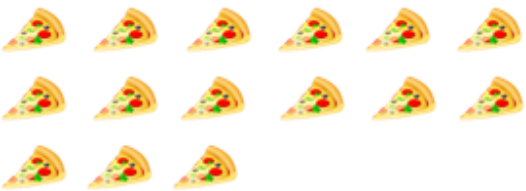	24 ÷ 4 = 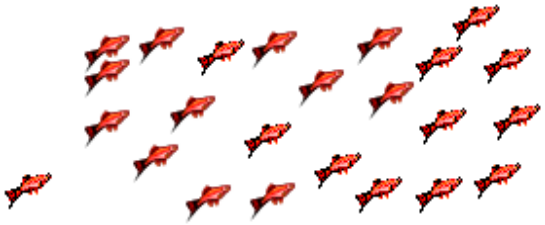
27 ÷ 3 = 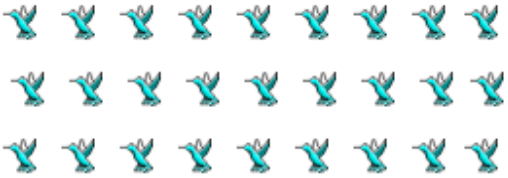	18 ÷ 3 = 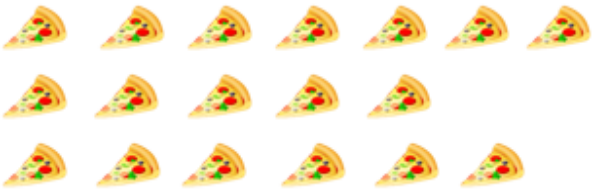